# How many can you see in the box?

Circle the correct answer

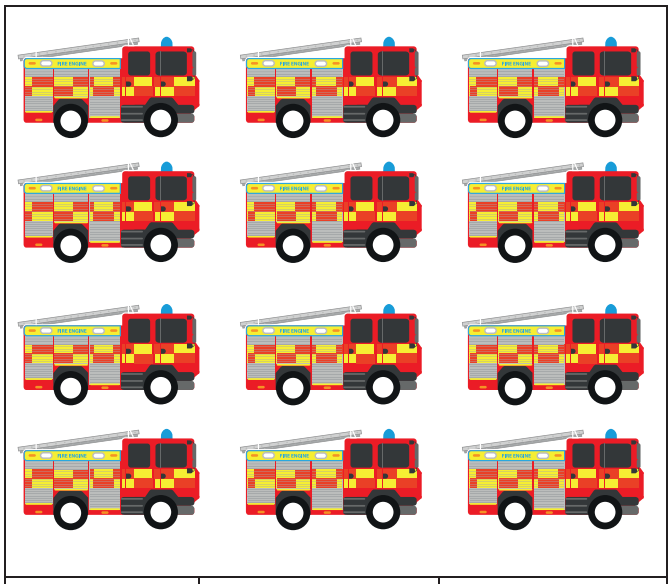

| | | |
|---|---|---|
| 10 | 12 | 13 |

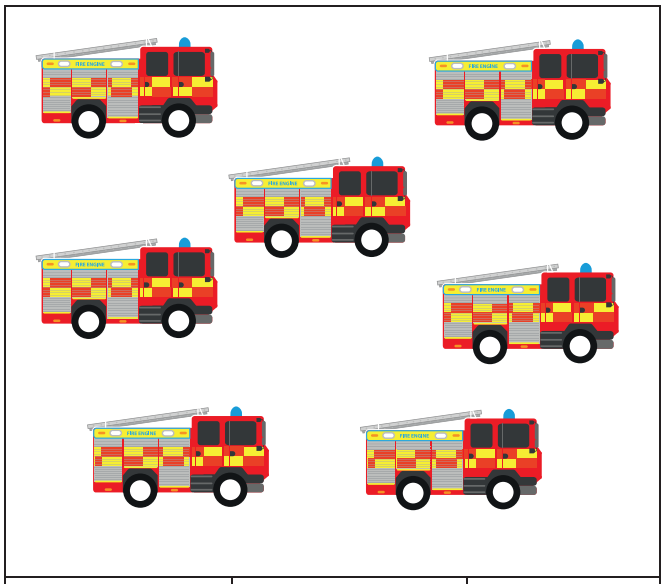

| | | |
|---|---|---|
| 7 | 9 | 6 |

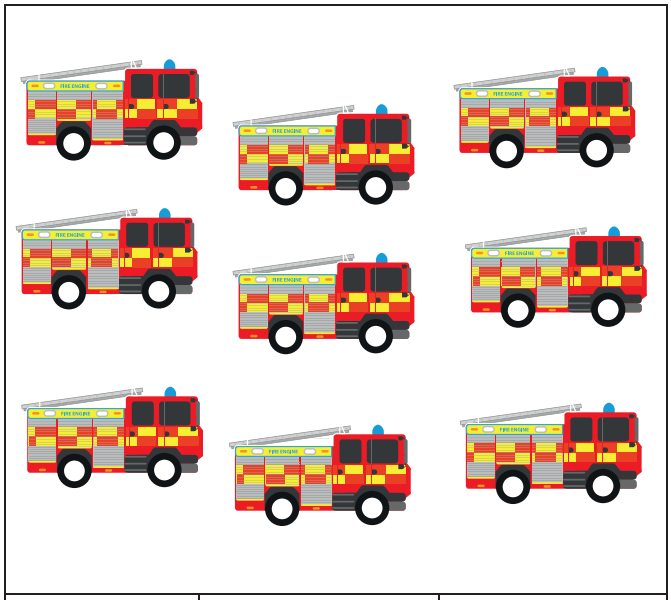

| | | |
|---|---|---|
| 9 | 10 | 8 |

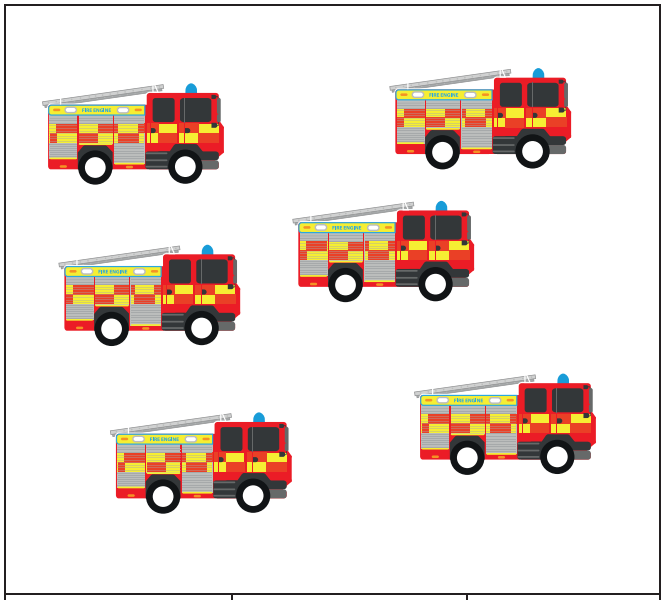

| | | |
|---|---|---|
| 5 | 8 | 6 |

## Bonus question

How many fire engines are there all together?

West Yorkshire Fire & Rescue Service

# How many can you see in the box?

Circle the correct answer

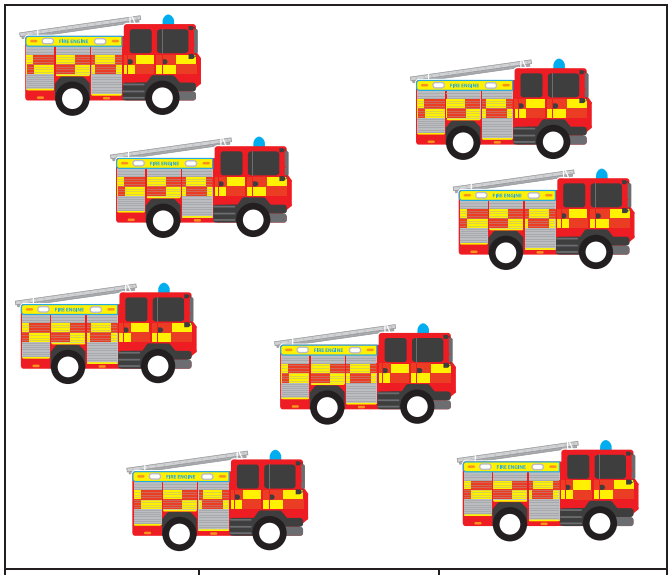

| | | |
|---|---|---|
| 9 | 8 | 7 |

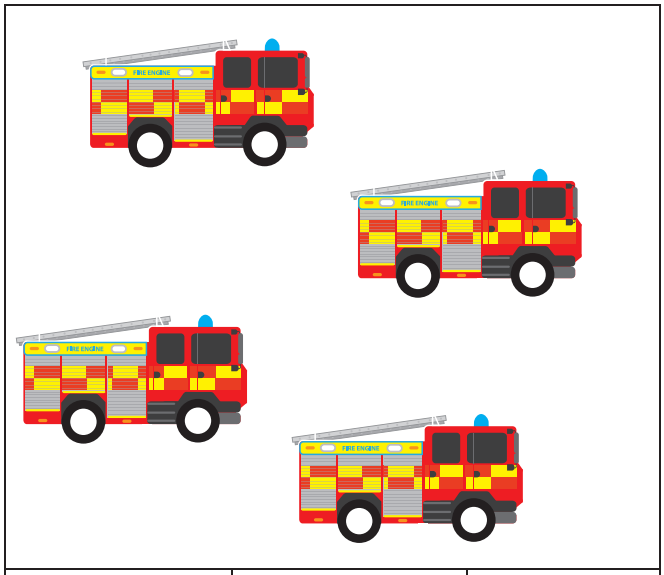

| | | |
|---|---|---|
| 5 | 4 | 3 |

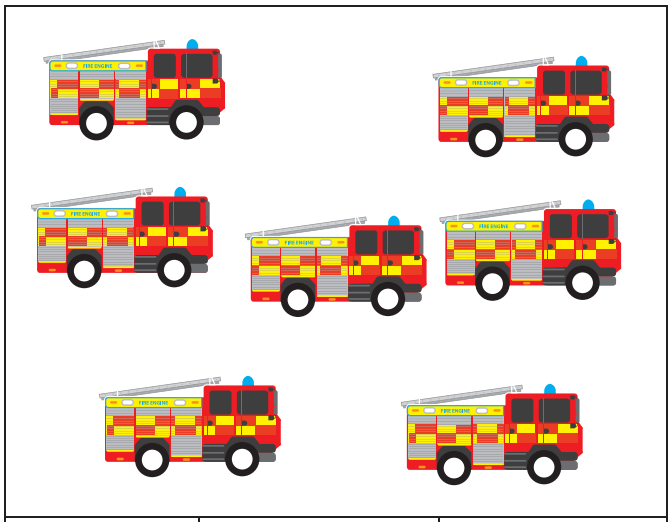

| | | |
|---|---|---|
| 9 | 7 | 8 |

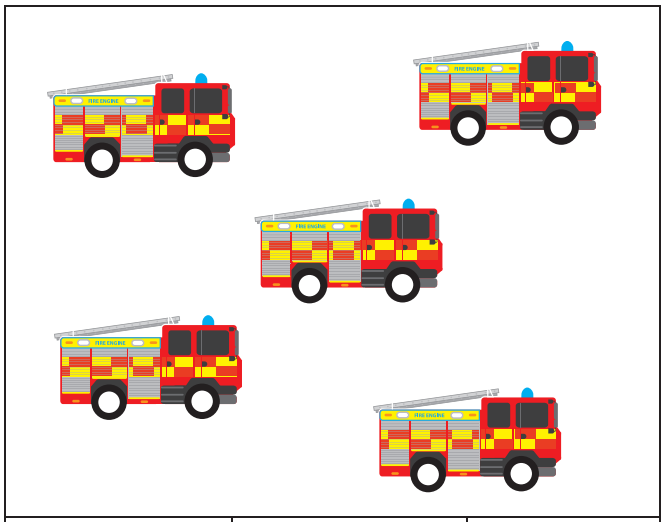

| | | |
|---|---|---|
| 5 | 4 | 6 |

## Bonus question

How many fire engines are there all together?

West Yorkshire Fire & Rescue Service